# SUBTRACTION

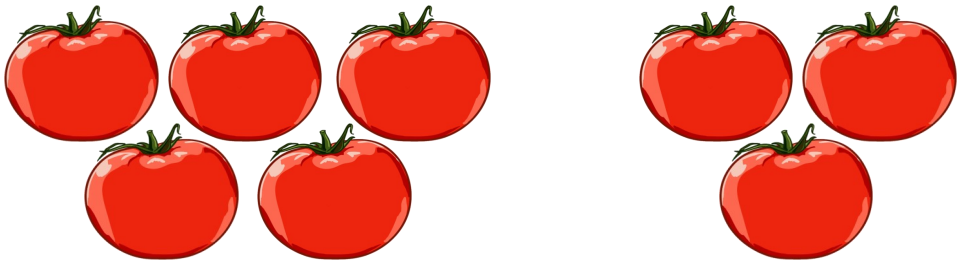

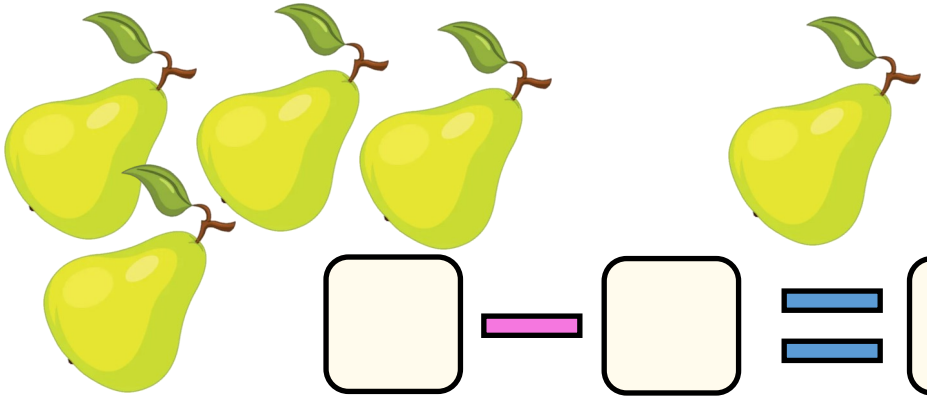

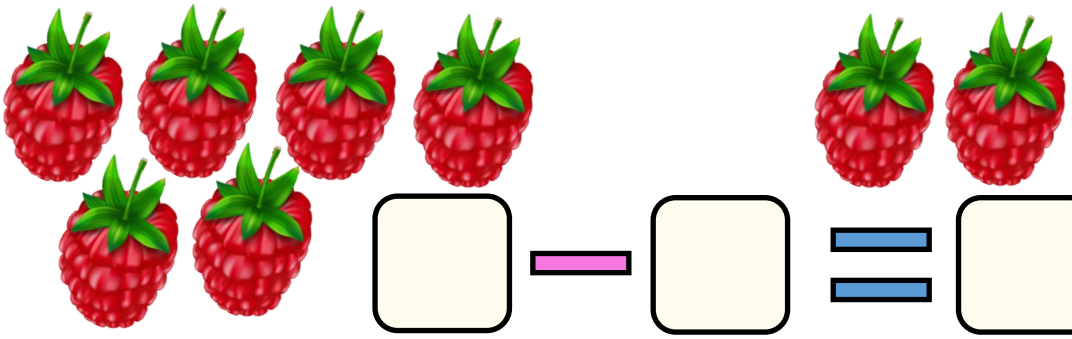

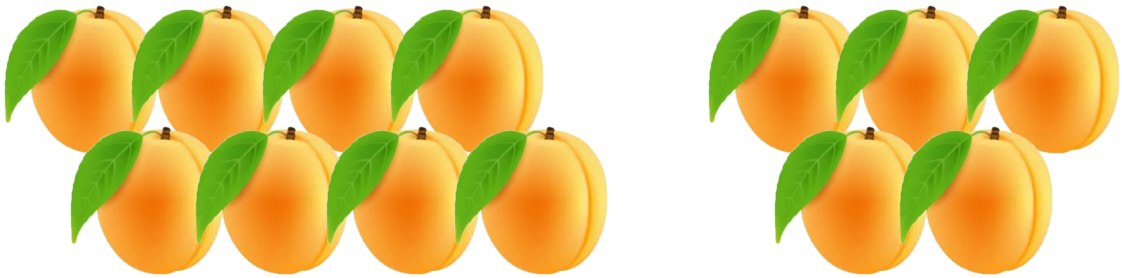

*Count the fruits, write the numbers in the boxes and find the difference!*

AcademySimple