MULTIPLICATION

Complete the multiplication equations!

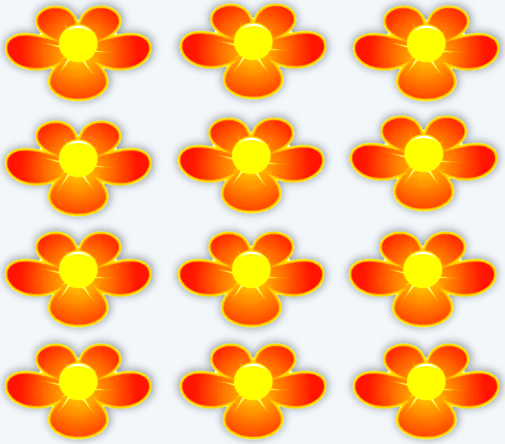

$\square \times 3 = 12$

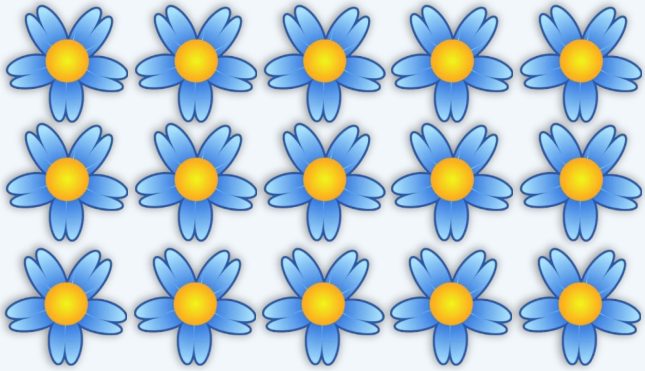

$3 \times \square = 15$

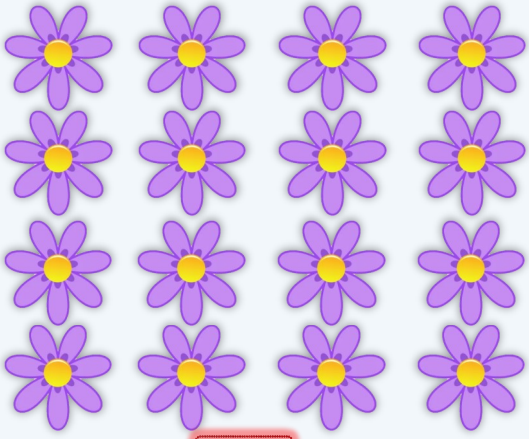

$4 \times \square = 16$

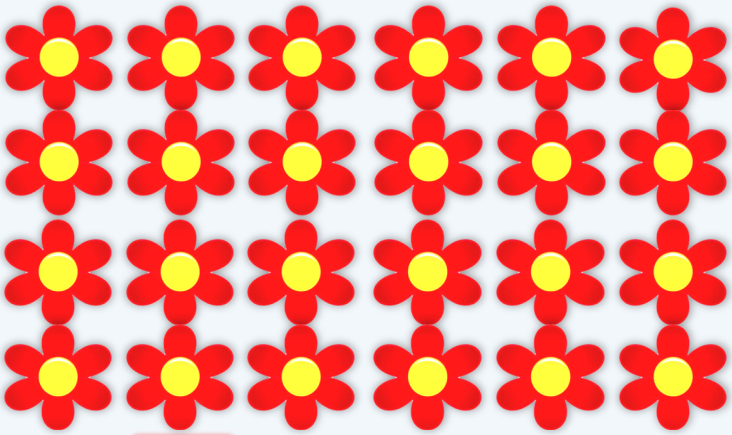

$\square \times 6 = 24$

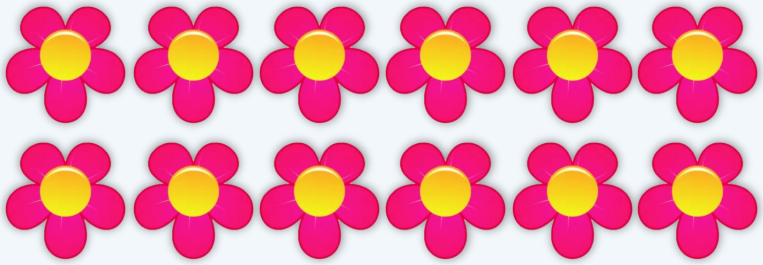

$2 \times \square = 12$

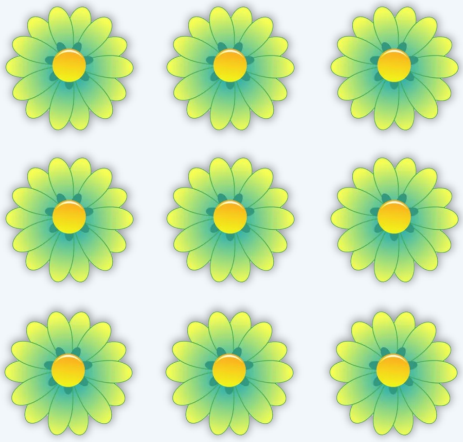

$3 \times \square = 9$

AcademySimple