FRACTIONS

Count the colored parts to find the fractions given.

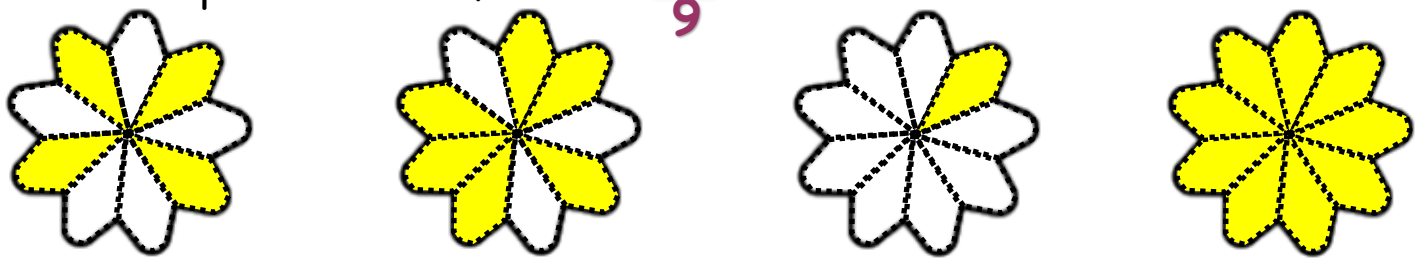

Which shape shows the fraction $\frac{1}{9}$?

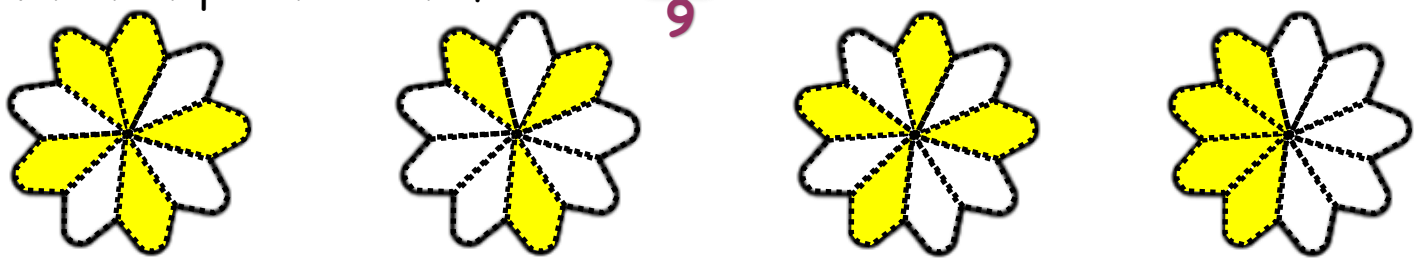

Which shape shows the fraction $\frac{5}{9}$?

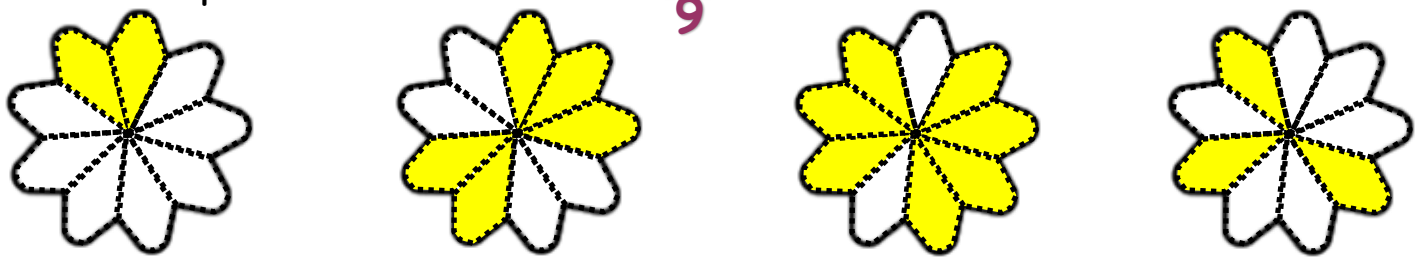

Which shape shows the fraction $\frac{3}{9}$?

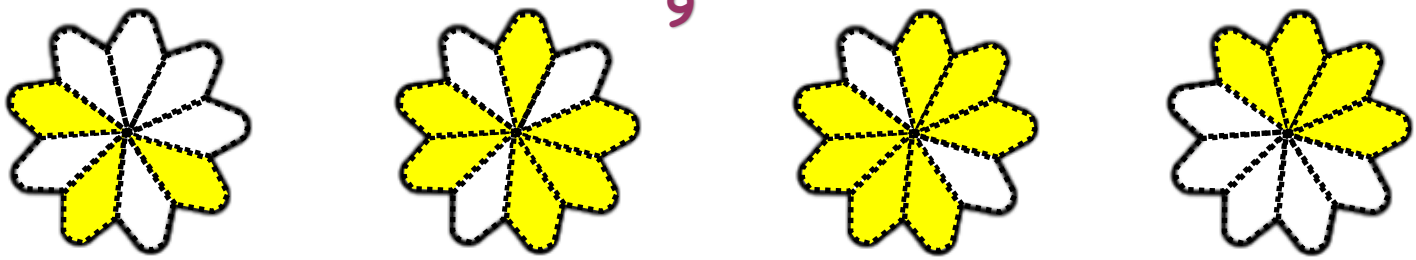

Which shape shows the fraction $\frac{6}{9}$?

AcademySimple